Photograph 1: Aerial image of kwaNonqaba – Question 1.5

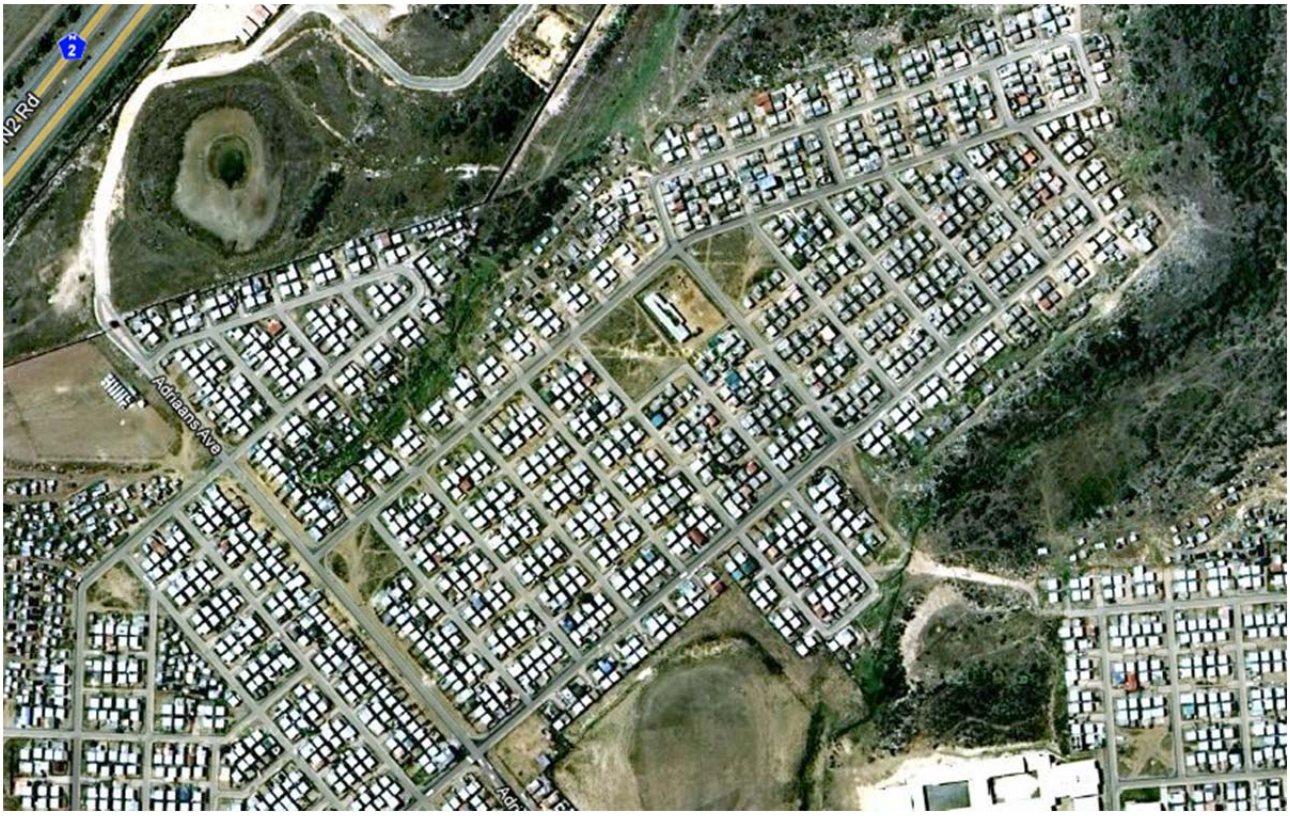

[Source: Google Earth]

Photograph 2: Settlement of kwaNonqaba – Question 1.5

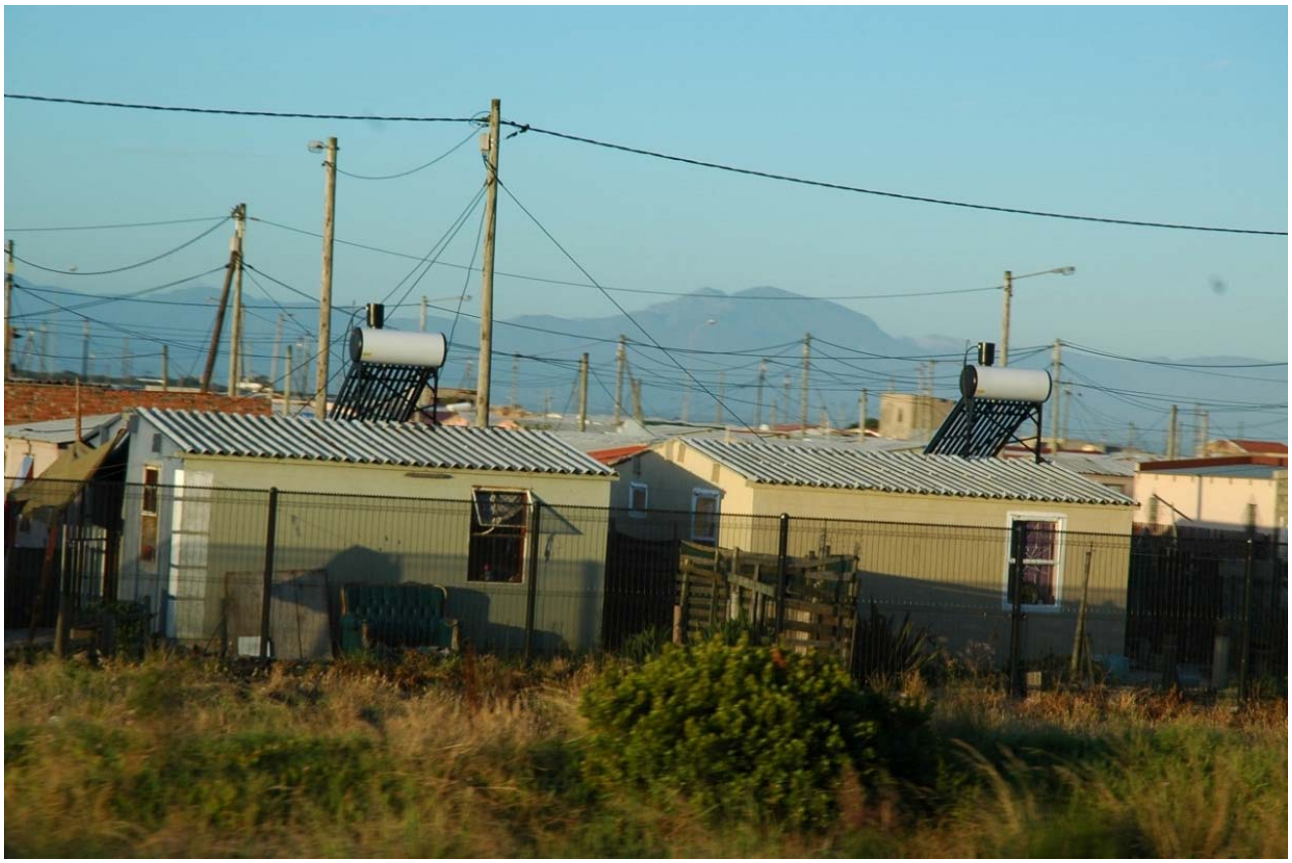

[Examiner's photograph]

Photograph 3: Satellite image of Funso – Question 2.1

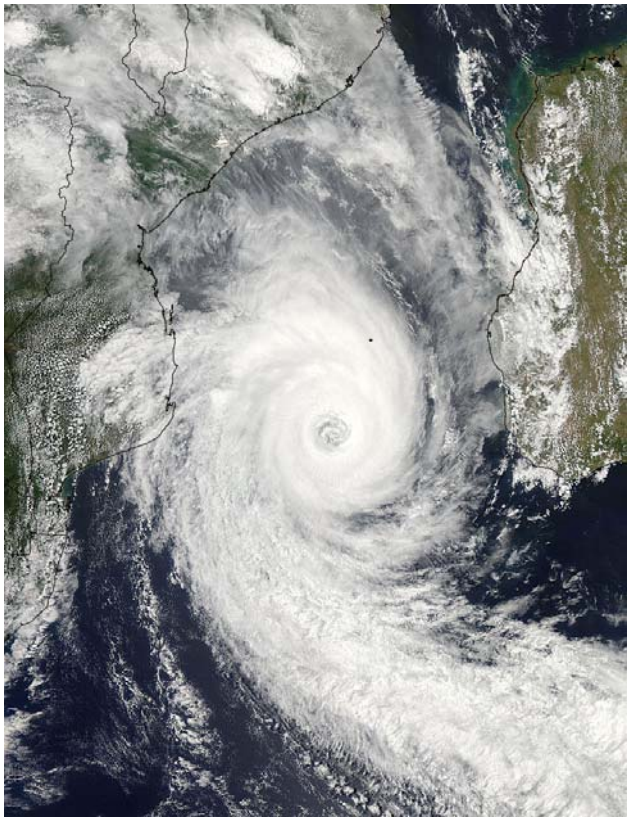

[Source: <sciencedaily.com>]

Photograph 4: Mass movement – Question 2.2

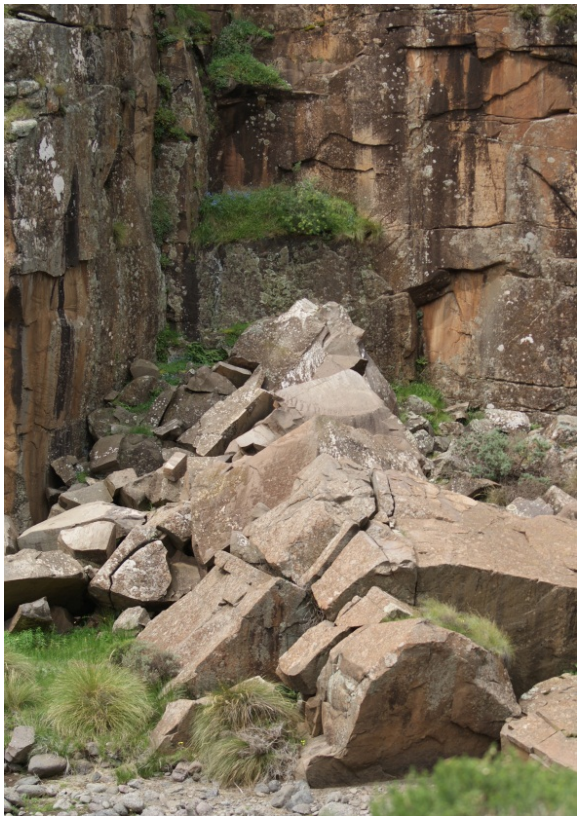

[Examiner's photograph]

Photograph 5: Mass movement – Question 2.2

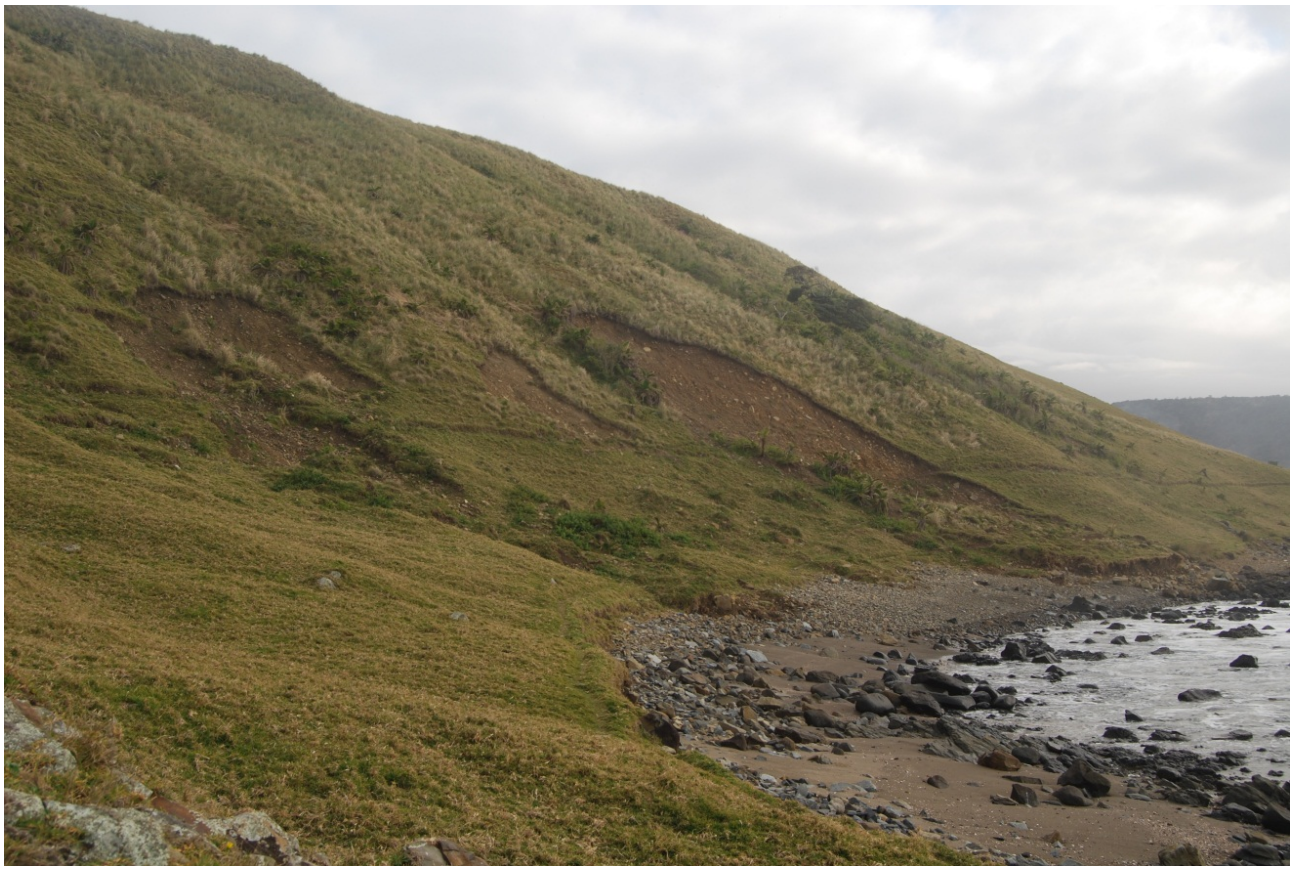

[Examiner's photograph]

IEB Copyright © 2012

Photograph 7: Urban climate – Question 2.4

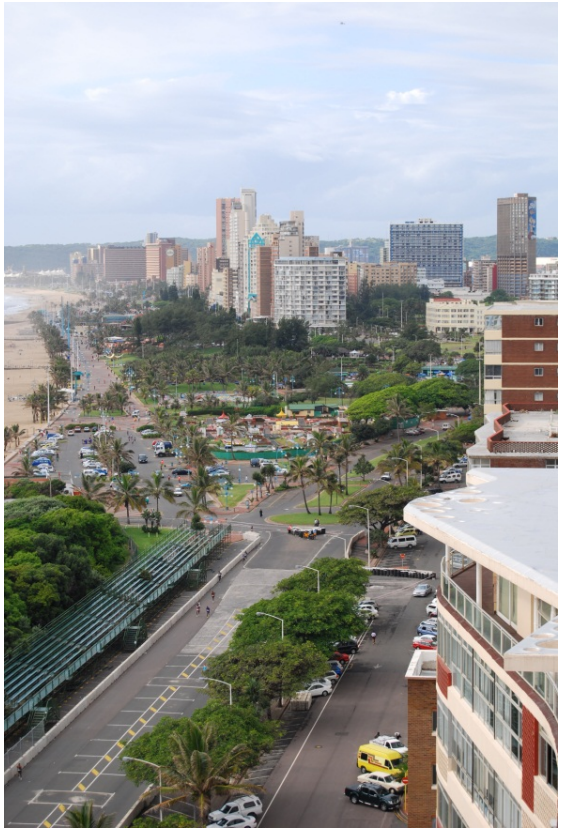

[Examiner's photograph]

Photograph 8: Urban climate – Question 2.4

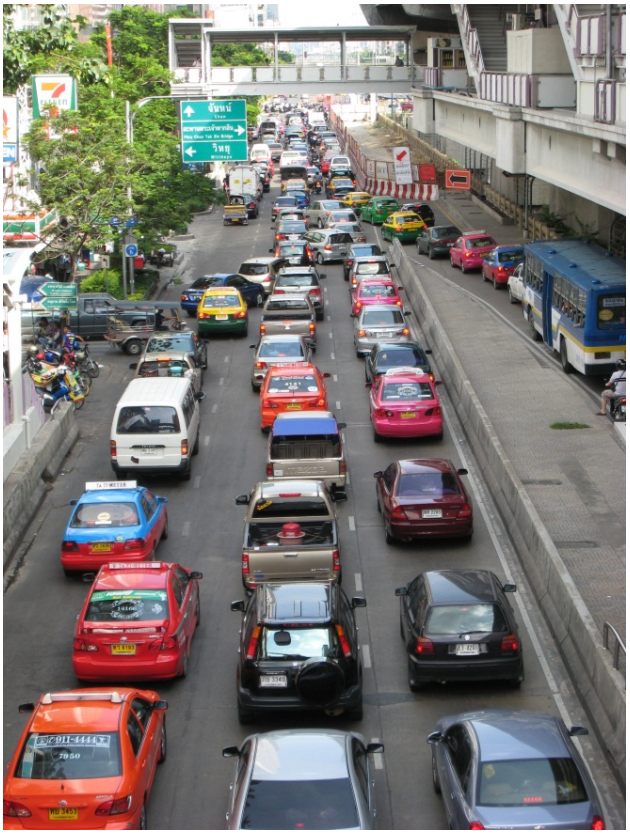

[Examiner's photograph]

Figure 8: Meteorological satellite image and synoptic weather map (11 February 2011) – Question 3.2

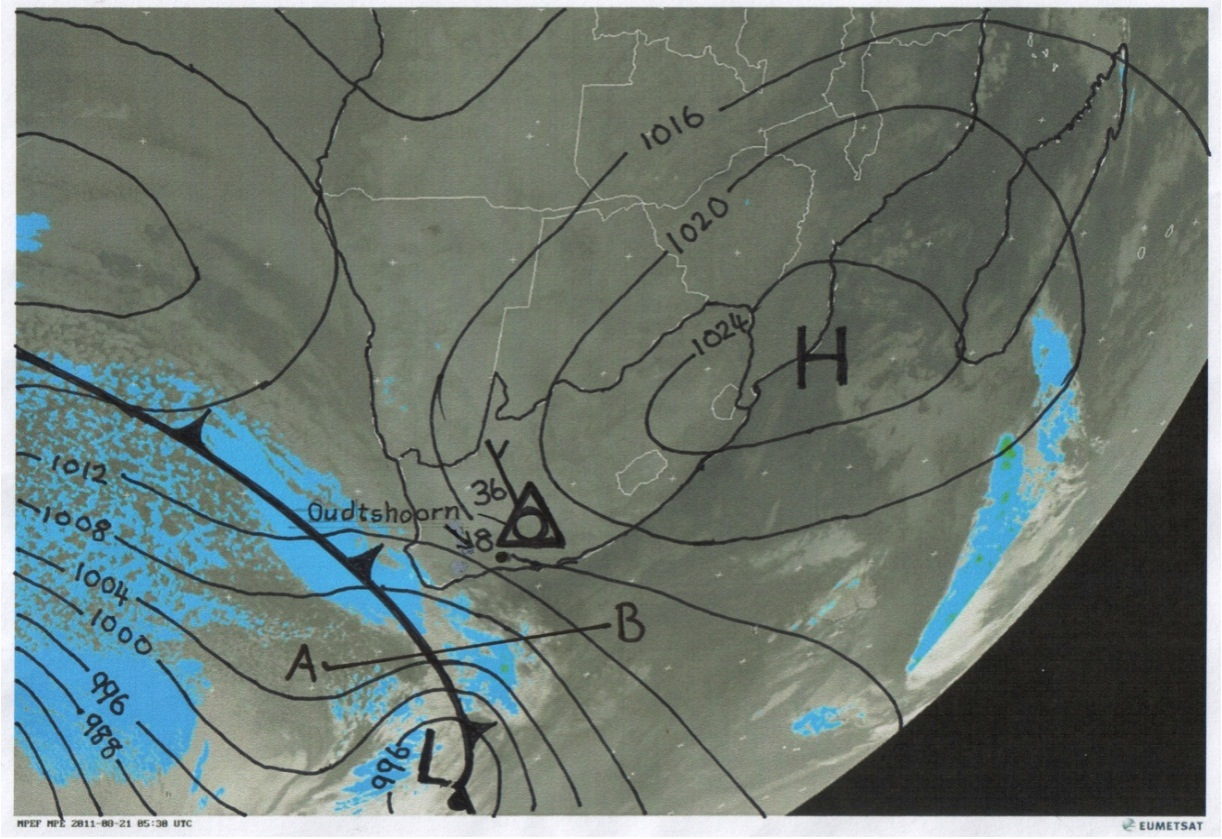

[Source: EUMETSAT, 11/02/2011]

Photograph 9: Typical Karoo landscape – Question 3.3

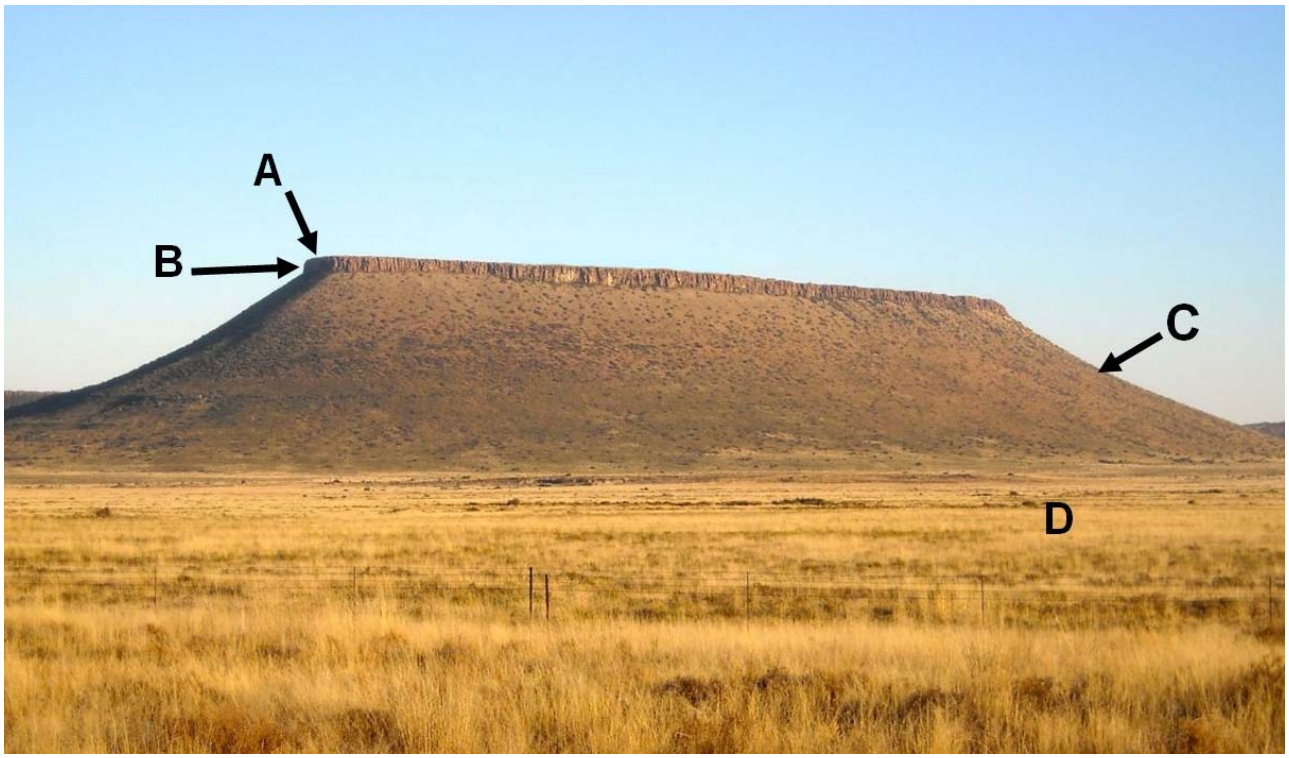

[Examiner's photograph]

Photograph 11: Google image of Prince Albert – Question 4.1

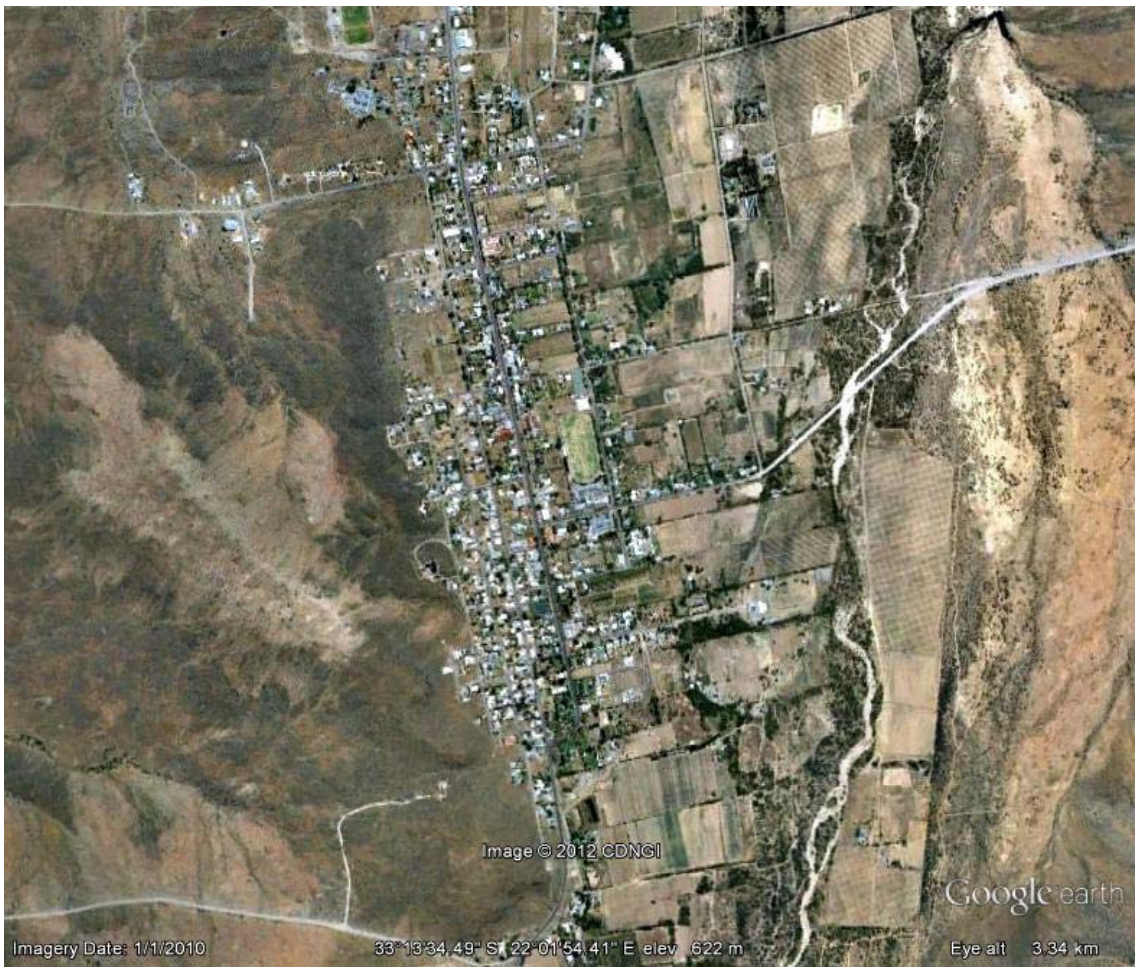

[Source: Google Earth]

IEB Copyright © 2012