basic education

Department:
Basic Education
REPUBLIC OF SOUTH AFRICA

# NATIONAL SENIOR CERTIFICATE

## GRADE 12

## CIVIL TECHNOLOGY

## NOVEMBER 2017

## MARKING GUIDELINES

**MARKS: 200**

**These marking guidelines consist of 19 pages.**

Copyright reserved

## QUESTION 1: CONSTRUCTION, SAFETY AND MATERIALS

1.1
- Never use unsafe supports such as step ladders, drums, loose bricks, or crates on the scaffolding. ✓
- The worker should have worn a safety harness/safety rope/. ✓
- The worker should ensure that there are sufficient guard rails on the scaffolding.
- Always wear protective clothing when working on scaffolding/non slip safety footwear.
- The worker should ensure that the area is free of liquids and obstacles. (2)

**ANY TWO OF THE ABOVE**

1.2
- To prevent electric shock. ✓
- To keep the power tools in a working condition.
- To ensure the safety of the user.
- Live exposed wires can cause electrocution or fire. (1)

**ANY ONE OF THE ABOVE**

1.3
- The worker can be injured by the moving blade. ✓
- Measuring tools/tools may be damaged when touching the moving blade.
- Moving parts of the machine can be damaged (1)

**ANY ONE OF THE ABOVE**

1.4
- Tamping rod/rod ✓
- Cone/frustum/mould ✓
- Base plate/waterproof base ✓
- Folding ruler, tape measure, steel ruler/level/straight edge
- Shovel (3)

**ANY THREE OF THE ABOVE**

1.5
- Concrete mixer/machine mixed ✓
- Ready mixed concrete (1)

**ANY ONE OF THE ABOVE**

1.6

| | | |
|---|---|---|
| 1.6.1 | B ✓ | (1) |
| 1.6.2 | C ✓ | (1) |
| 1.6.3 | D ✓ | (1) |
| 1.6.4 | F/M ✓ | (1) |
| 1.6.5 | G ✓ | (1) |
| 1.6.6 | J ✓ | (1) |
| 1.6.7 | L ✓ | (1) |

1.6.8 I ✓ (1)

1.6.9 H ✓ (1)

1.6.10 A ✓ (1)

1.7 1.7.1

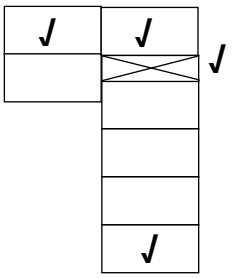


(4)

1.7.2 **PLAN COURSE OF A QUOIN IN ENGLISH BOND/ CORNER BUILT IN ENGLISH BOND ✓** (1)

| **ASSESSMENT CRITERIA** | **MARK** | **CANDIDATE'S MARK** |
|---|---|---|
| Stretcher course | 1 | |
| Corner brick | 1 | |
| Queen closer | 1 | |
| Header course | 1 | |
| **TOTAL** | **4** | |

1.7.3
- The queen closer creates the bond in the wall/quarter lap. ✓
- The queen closer closes the gap in the wall in the header course.
- The queen closer prevents a straight vertical mortar joint.

**ANY ONE OF THE ABOVE** (1)

1.8

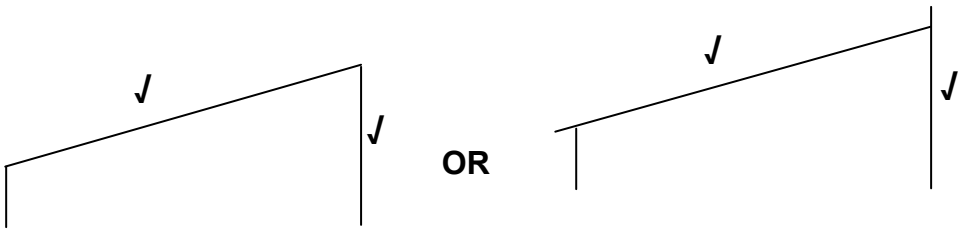


(2)

| **ASSESSMENT CRITERIA** | **MARK** | **CANDIDATE'S MARK** |
|---|---|---|
| Supporting walls | 1 | |
| Roof | 1 | |
| **TOTAL** | **2** | |

1.9 1.9.1

- A brush/sponge can be used to apply paint to a ceiling. ✓
- A roller can be used to apply paint to a ceiling.
- A spray gun/spray-painting equipment can be used to apply paint to a ceiling.
- A sponge can be used to apply paint to a ceiling.

**ANY ONE OF THE ABOVE** (1)

1.9.2

- Painting it with a brush will avoid fine paint spray on the walls and the floors. ✓
- Using a roller will be quicker than using a brush/prevent stripes.
- Spray painting will be quicker that painting with a brush and a roller.
  A sponge can be used for the decorative application of paint.
- **ANY ONE OF THE ABOVE OR ANY OTHER ACCEPTABLE ANSWER** (1)

1.10 1.10.1 Skirting/tile skirting ✓ (1)

1.10.2 Cornice ✓ (1)

**ANY SUITABLE MATERIAL INDICATED FOR THE MANUFACTURING OF THE ABOVE COMPONENTS WILL BE ACCEPTED.**

**[30]**

## QUESTION 2: ADVANCED CONSTRUCTION AND EQUIPMENT

2.1 2.1.1 D ✓ (1)

2.1.2 B ✓ (1)

2.1.3 B ✓ (1)

2.1.4 D ✓ (1)

2.1.5 C ✓ (1)

2.2 2.2.1 Dumpy level/surveying instrument/levelling instrument ✓ (1)

2.2.2
- To measure vertical and horizontal heights/levels ✓
- To measure vertical and horizontal angles
- To measure distances
- It is used for surveying/setting out of buildings. (1)

**ANY ONE OF THE ABOVE**

2.2.3 Tripod/baseplate ✓ (1)

2.2.4 Telescopic staff/levelling rod ✓ (1)

2.2.5
- To prevent it from getting damaged and wet. ✓
- To protect the instrument against dust/moisture/bumps/sun
- It is fragile. (1)

**ANY ONE OF THE ABOVE**

2.3 2.3.1 Rib and block concrete ✓ (1)

2.3.2 A – Concrete floor slab/concrete/slab. ✓
B – Concrete hollow block/rib block/block ✓
C – Reinforced steel mesh/reinforcement bars/bars ✓ (3)

2.3.3
- The rib and block method can be used anywhere, even in water. ✓
- Components are precast, thus it saves a lot of building time.
- Placing is relatively quick.
- Provides excellent resistance against soil movement.
- Work can proceed, despite the weather conditions.
- Plastering the underside of the floor can take place without any delays.
- No extensive formwork or shuttering is necessary.
- It is approximately 30% lighter than in situ floor slabs.
- No skilled labour is required as the supply company also does the installation.
- It is cheaper. (1)
- Less quantity of material is used.

**ANY ONE OF THE ABOVE**

2.4 2.4.1 A - Wall tie ✓
B - Damp proof course/DPC ✓ (2)

2.4.2
- Under the window sill ✓
- Under floor slab/Between the sub- and super structure
- At the base of external and internal walls
- Vertically at jambs or door frames
- Roof/parapet wall
- Above the lintel of a cavity wall (1)

**ANY ONE OF THE ABOVE**

2.4.3 The cavity in the walls are to:
- prevent rain water from penetrating the inner skin of the wall. ✓
- provide high insulation against heat, cold and sound.
- enable the use of cheaper or alternative materials for inner skin of the wall.

**ANY ONE OF THE ABOVE** (1)

2.5 Intrados – Is the inner surface of arches ✓
Extrados – Is the outer surface of arches ✓ (2)

2.6 2.6.1 Cube/Cube mould/Mould ✓ (1)
**ANY ONE OF THE ABOVE**

2.6.2 Tamping rod/Rod/Trowel/Shovel ✓ (1)
**ANY ONE OF THE ABOVE**

2.6.3 Cube test ✓ (1)

2.6.4
- The test is done to determine the compressive strength/crushing strength of concrete. ✓
- Test the strength of concrete. (1)

**ANY ONE OF THE ABOVE**

2.7

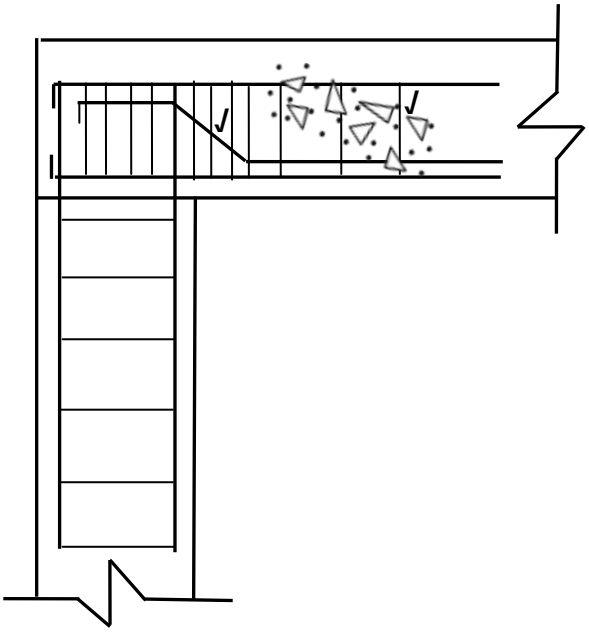


| ASSESSMENT CRITERIA | MARK | CANDIDATES MARK |
|---|---|---|
| Shear bar correctly drawn | 1 | |
| Stirrups correctly drawn and spaced | 1 | |
| **TOTAL** | **2** | |

(2)

2.8 2.8.1 Twisted ribbed bar ✓

2.8.2 Ribbed bar ✓ (2)

2.9 2.9.1

- Wooden planks/timber ✓
- Block board
- Laminated board
- Shutter board
- Plywood boards
- Metal shutter (1)

**ANY ONE OF THE ABOVE**

2.9.2 B – Wedges ✓
C –Yoke ✓
D – Clamp/Cleat ✓
E – Threaded rod/bolt and nut/bolt ✓ (4)

2.9.3

- The yokes will not be tightened/Yokes will not be able to be joined. ✓
- The formwork will not be kept in place/collapse.
- The formwork will not be square.
- The yokes will not be in place.
- The formwork will not be rigid.
- Concrete will escape from the corners of the formwork. (1)

**ANY ONE OF THE ABOVE**

2.10
- There is insufficient soundproofing ✓
- There is less insulation against cold and heat
- It cannot be use externally
- The dry wall can easily be damaged/burnt (1)
- The dry wall cannot carry heavy loads

**ANY ONE OF THE ABOVE**

2.11

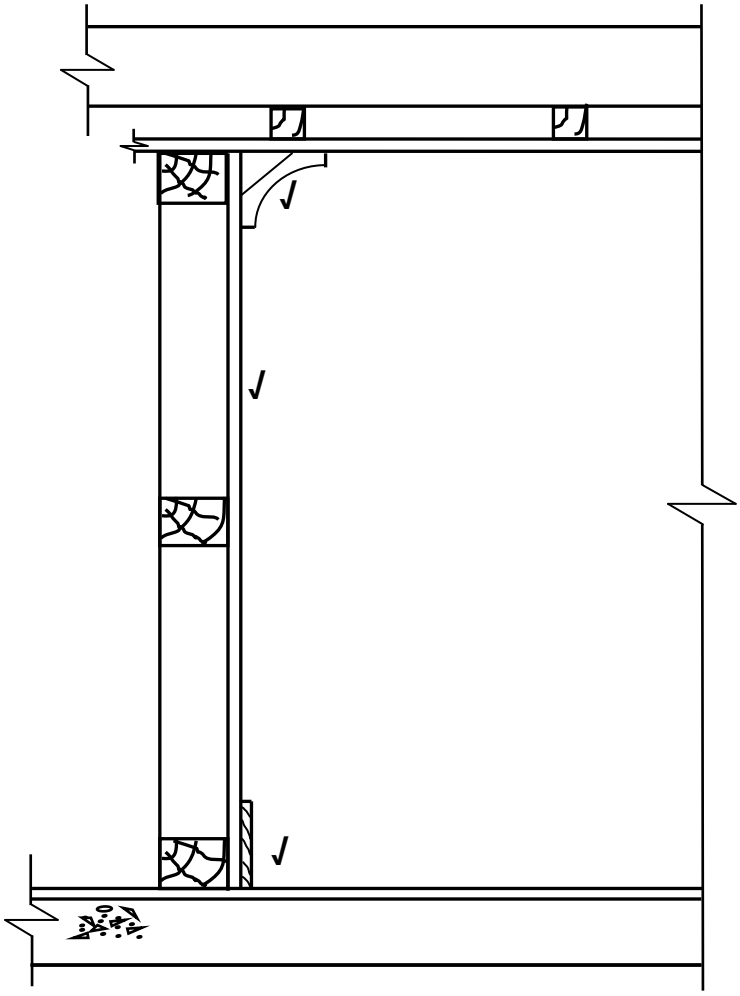


| ASSESSMENT CRITERIA | MARK | CANDIDATES MARK |
|---|---|---|
| Cladding correctly drawn | 1 | |
| Cornice/moulding at ceiling correctly drawn | 1 | |
| Skirting/quadrant at floor correctly drawn | 1 | |
| **TOTAL** | **3** | |

(3)

2.12
- Preformed concrete piles ✓
- Steel tube caisson piles
- Driven in-situ piles
- Short bored piles (1)

**ANY ONE OF THE ABOVE**

**[40]**

## QUESTION 3: CIVIL SERVICES

3.1 3.1.1 S – trap ✓ (1)

3.1.2 To prevent sewer-gas (foul air) from the sewerage system to enter the building. ✓ (1)

3.2
- The season/Cloud cover/weather conditions ✓
- Time of day ✓
- Duration of sunshine
- Cleanliness of glass panel
- Shadows over glass panels
- The intensity of direct sunlight
- The position/orientation of the panel to north
- Pitch of the panel
- The type of solar heater/panel (2)

**ANY TWO OF THE ABOVE**

3.3 3.3.1 Heating element/Element ✓ (1)

3.3.2
- The cold water inlet is placed at the bottom of the geyser so that the incoming cold water does not mix with the hot water/incoming cold water heated by the element. ✓
- The hot water outlet is placed at the top to discharge hot water which is concentrated at the top of the geyser. ✓ (2)

**OR ANY OTHER ACCEPTABLE ANSWER**

3.3.3 Temperature and pressure safety valve/Safety valve/Pressure valve ✓ (1)

3.4 3.4.1
- The grid receives/drains storm water/allow storm water to enter storm water system/pipe. ✓
- Water is guided to flow off our roads on to the road kerbs and then into the road channel into the storm water pipes.
- Prevent waste like paper and plastic bags to block the storm water pipes.
- For safety purposes (1)

**ANY ONE OF THE ABOVE OR ANY OTHER ACCEPTABLE ANSWER**

3.4.2
- Roads will overflow with storm water. ✓
- Damage to the roads may be possible because of the storm water.
- Storm water will not be able to enter the grid. (1)
- Storm water will flood surrounding areas

**ANY ONE OF THE ABOVE OR ANY OTHER ACCEPTABLE ANSWER**

3.5
- Wind pump ✓
- Submersible water pump ✓
- Water pump
- Manual hand pump/hand pump
- Electric pump
- Solar powered pump (2)

**ANY TWO OF THE ABOVE**

3.6

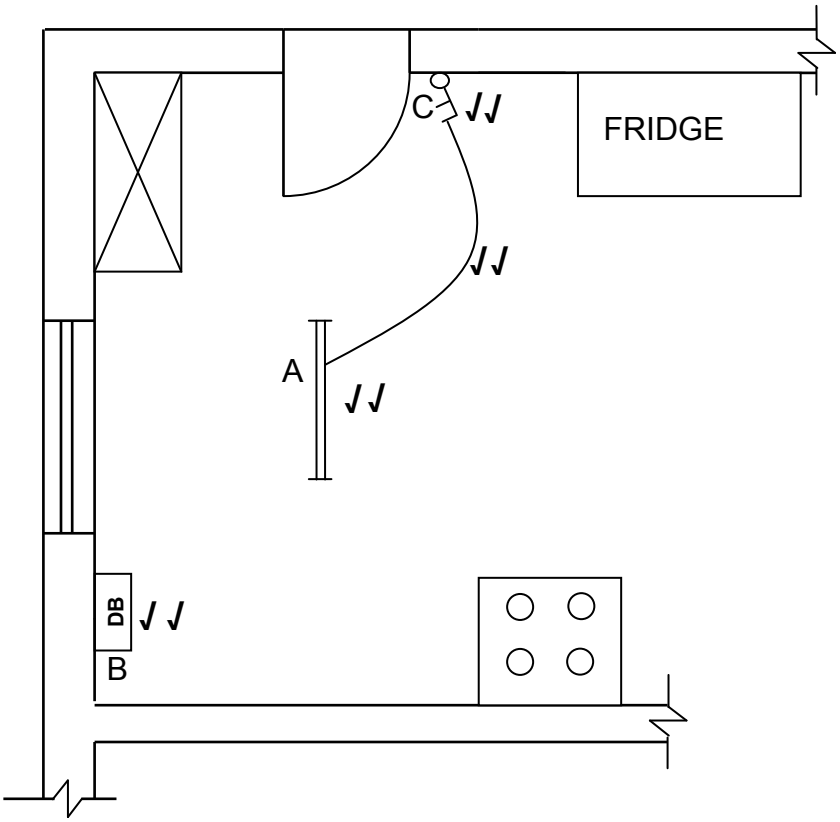


| ASSESSMENT CRITERIA | MARK | CANDIDATES MARK |
|---|---|---|
| Fluorescent light | 2 | |
| Distribution board | 2 | |
| Double-pole light switch (one-way) | 2 | |
| Electric wiring | 2 | |
| **TOTAL** | **8** | |

**DRAWING SYMBOLS IN TEXTBOOKS FOR ABOVE ITEMS WILL ALSO BE ACCEPTED** (8)

3.7

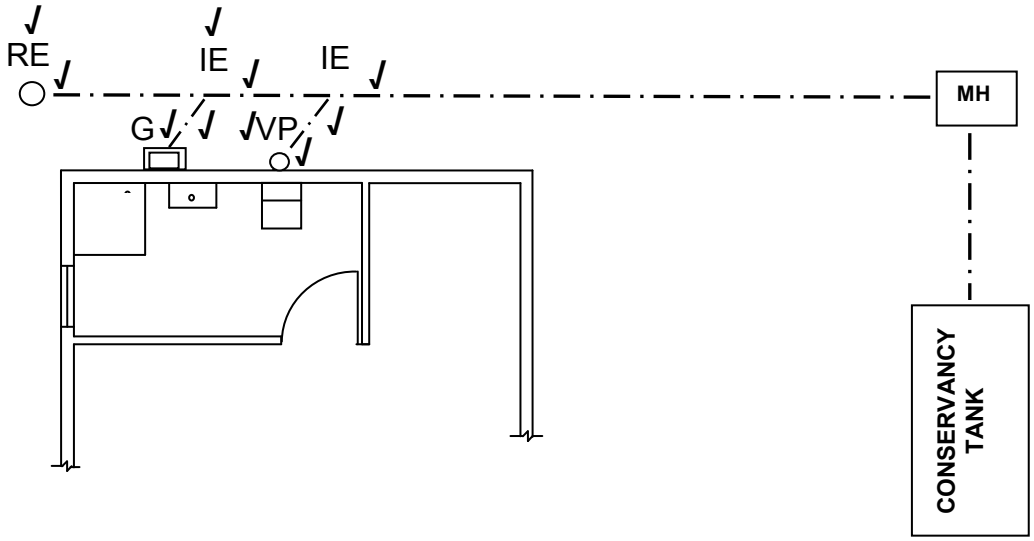


| ASSESSMENT CRITERIA | MARK | CANDIDATE'S MARK |
|---|---|---|
| Rodding eye | 1 | |
| Gully | 1 | |
| Ventilation pipe/Vent pipe | 1 | |
| Branch pipes 45° | 2 | |
| Inspection eyes | 2 | |
| Any THREE abbreviations | 3 | |
| **TOTAL** | **10** | |

(10)
**[30]**

## QUESTION 4 QUANTITIES AND CALCULATIONS AND JOINING

4.1 4.1.1 Chipboard/drywall/counter sunk head screw/pozi drive screw ✓
Use:
Joining fabricated boards/machine made boards/board products/timber ✓ (2)

4.1.2 Steel cut nail/masonry nail ✓
Use:
Mainly used to fix skirting and cleats to brickwork ✓

**OR**

Oval nail
Use:
Used at edge of timber to prevent the timber from splitting

**OR**

Floor nail
Use:
Used to secure floor planks (2)

4.1.3 Sleeve anchor/Rawlbolt ✓
Use:
Fixing objects into concrete and brickwork/to join truss hangers against a wall ✓ (2)

4.2
- Wire nails/clamp/hurricane clamps ✓ (1)

4.3 Nails:
- Quicker to drive in than screws ✓
- Available in a variety of lengths, thicknesses and strengths ✓
- Various heads for invisible or decorative use
- Cheaper than screws
- Can be made of rust proof material (copper or stainless steel)
- Can be quickly removed
- Tough and resilient
- Can be straightened and reused
- Nails requires a less skilful worker
- Not as time consuming as when inserting screws.
- Application of nails is much faster than screws. (2)

**ANY TWO OF THE ABOVE**

4.4
- Copper pipe/polycop pipes/PVC pipes/Composite pipes ✓ (1)

| | | | |
|---|---|---|---|
| 4.5 | 4.5.1 | 38/38 mm ✓ | (1) |
| | 4.5.2 | 3 ✓ | (1) |
| | 4.5.3 | 3 374/3 374 mm ✓ | (1) |
| | 4.5.4 | 3 600/3 600 mm ✓ | (1) |
| | 4.5.5 | 9 600/9 600 mm ✓ | (1) |
| | 4.5.6 | 3 600/3 600 mm ✓ | (1) |
| | 4.5.7 | 17 250/17 250 mm ✓ | (1) |

4.6

| A | B | C | D |
|---|---|---|---|
| | | | Inside measurement of: |
| | | | Long walls = 7 000 mm – 2/220 mm ✓ |
| | | | = 6 560 mm ✓ |
| | | | Short walls = 4 000 mm – 2/220 mm ✓ |
| | | | = 3 560 mm ✓ |
| | | | (4) |
| 1/ | 6,56 | | Inside area of the room is |
| | 3,56 ✓ | 23,35 $m^2$ ✓ | |
| | | | (2) |
| | | | Area of one ceiling board: |
| 1/ | 4,2 ✓ | | One board is 4 200 mm x 1 200 mm |
| | 1,2 ✓ | 5,04 $m^2$ ✓ | (3) |
| | | | |
| | | | Length of skirting: |
| | | | = (6 560 + 3 560) x 2 ✓ |
| | | | = 20 240 ✓ – 3 000 mm ✓ |
| | | | = 17,24 m ✓ |
| | | | **OR** |
| | | | = 13 120 ✓ + 7 120 ✓ - 3 000 mm ✓ |
| | | | = 17 240 mm |
| | | | = 17,24 m ✓ |
| | | | **OR** |
| | | | = 6 560 + 6 560 ✓ + 3 560 + 3 560 ✓ - 3 000 mm ✓ |
| | | | = 17 240 mm |
| | | | = 17,24 m ✓ |
| | | | (4) |

**[30]**

**IF A CANDIDATE DID NOT USE THE ANSWER SHEET TWO MARKS MUST BE DEDUCTED FROM THE TOTAL**
**IF A CANDIDATE DID NOT CONVERT TO METRES THE CANDIDATE SHOULD NOT BE PENALISED BUT THE FINAL ANSWER MUST BE IN SQUARE METRES/METRES**
**IF THE CANDIDATE WROTE THE MEASUREMENTS IN THE WRONG COLUMN ONE MARK MUST BE DEDUCTED FROM THE TOTAL**

## QUESTION 5: APPLIED MECHANICS

5.1 5.1.1

$$\frac{(A1 \times d) + (A2 \times d)}{\text{Total area}}$$

✓ ✓ ✓ ✓

$$= \frac{(3\,600\ mm^2 \times 30\ mm) + (675\ mm^2 \times 25\ mm)}{4\,275\ mm^2\ ✓}$$

✓ ✓

$$= \frac{108\,000\ mm^3 + 16\,875\ mm^3}{4\,275\ mm^2}$$

$$= \frac{124\,875\ ✓\ mm^3}{4\,275\ mm^2}$$

$$= 29{,}21\ ✓\ mm\ ✓$$

**OR**

| Part | Area A (A) | X | AX |
|---|---|---|---|
| 1 | 3 600 mm² ✓ | 30 mm ✓ | 3 600 mm x 30 mm = 108 000 mm³ ✓ |
| 2 | 675 mm² ✓ | 25 mm ✓ | 675 mm x 25 mm = 16 875 mm³✓ |
| ∑ | 4 275 mm² ✓ | | 124 875 mm³ |

$$X = \frac{\sum Ax}{\sum A}$$

$$= \frac{124\,875\ ✓\ mm^3}{4\,275\ mm^3}$$

$$= 29{,}21\ ✓\ mm\ ✓$$

**IF A CANDIDATE SWOP AREA 1 AND 2 AROUND DEDUCT 1 MARK** (10)

5.2.1

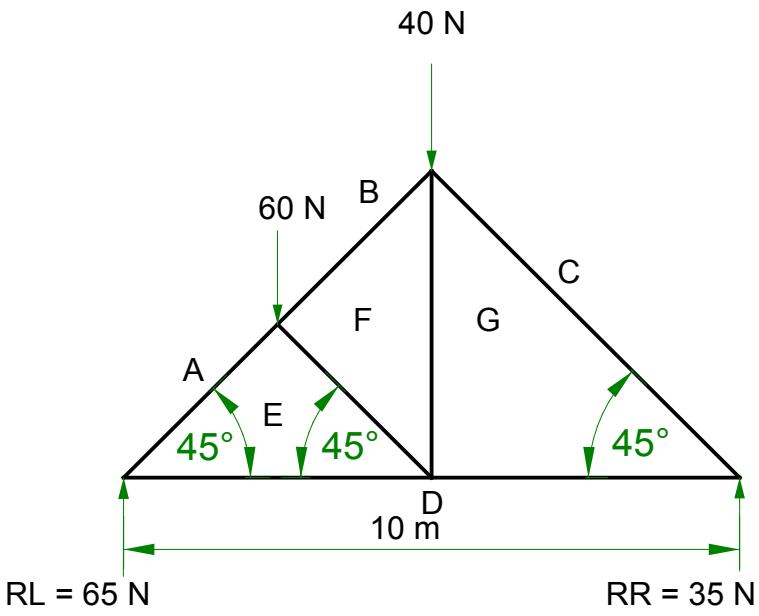


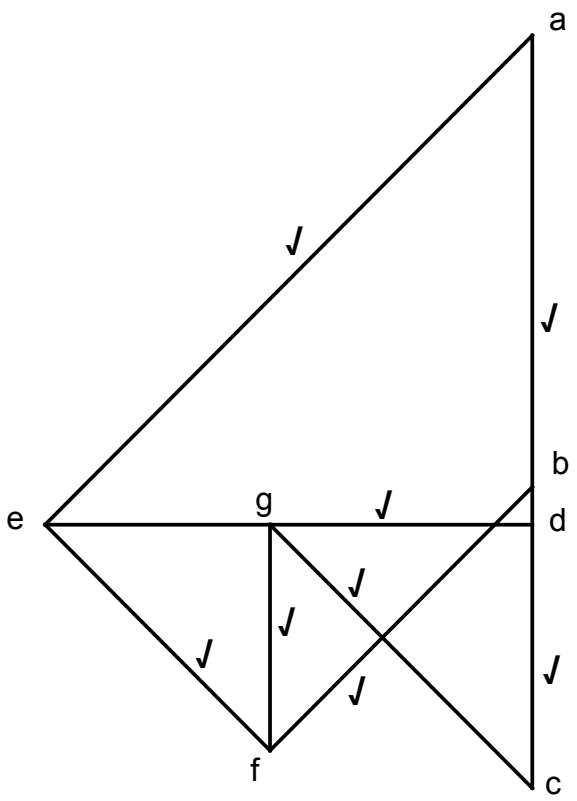


(8)

5.2.2

| MEMBER | NATURE | MAGNITUDE |
|---|---|---|
| AE | Strut ✓ | 92 N ✓ |
| DG | Tie ✓ | 35 N ✓ |

(4)

Tolerance of 1 N to either side
**NOT TO SCALE DUE TO ELECTRONIC TRANSFER.**
**USE A MASK TO MARK THIS QUESTION.**
**IF THE CANDIDATE WROTE THE MEASUREMENTS IN THE WRONG COLUMN ONE MARK MUST BE DEDUCTED FROM THE TOTAL**

5.3 5.3.1 20 N/m ✓ (1)

5.3.2 8 m ✓ (1)

5.3.3 4 m ✓ (1)

5.3.4

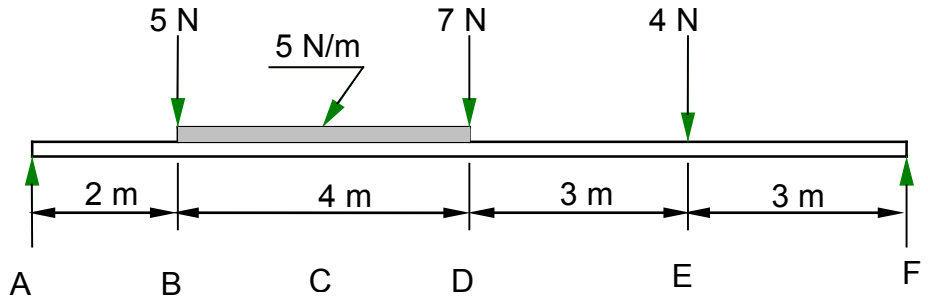


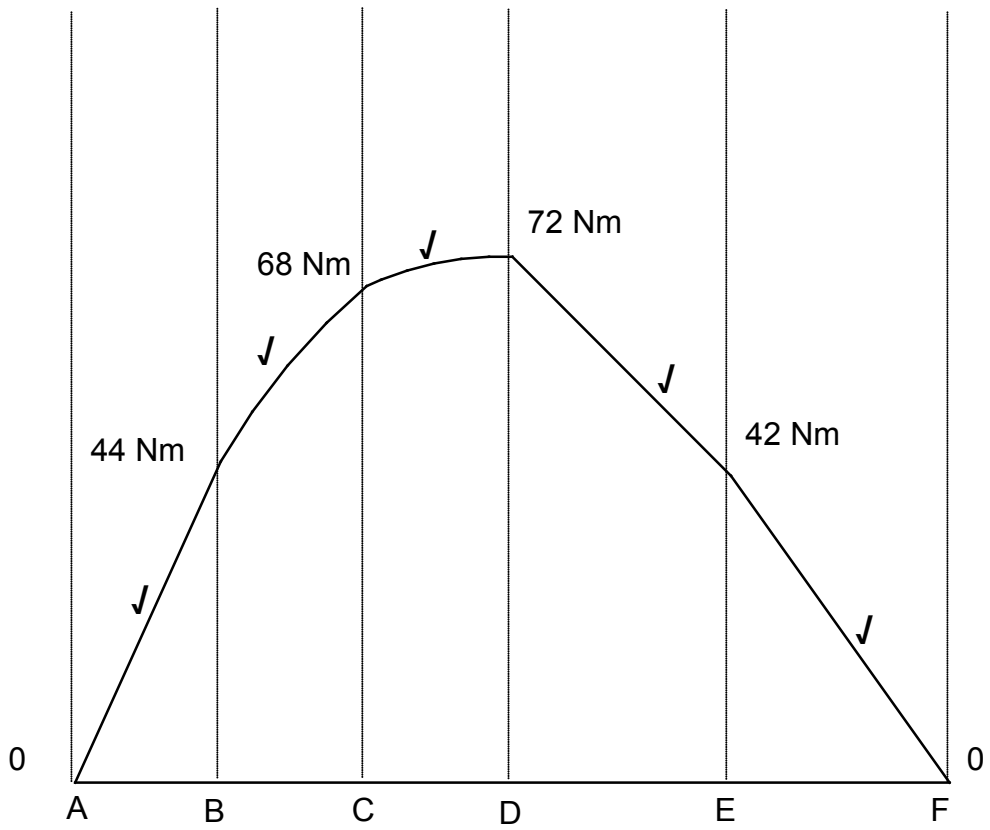


If the lines between B and D are straight lines no marks may be awarded for these lines.
**NOT TO SCALE DUE TO ELECTRONIC TRANSFER.** (5)
**USE A MASK TO MARK THIS QUESTION.**
**BECAUSE DISTANCES BETWEEN AB, BC, ECT. MAY DIFFER ON THE ANSWER SHEETS OF THE PROVINCES.**

**[30]**

**ANSWER SHEET 6.1**

| NO. | QUESTIONS | ANSWERS | MARKS |
|---|---|---|---|
| 1 | Name the title of the drawing | South Elevation ✓ | 1 |
| 2 | Identify number **1.** | Ridge/Ridge capping/Ridging ✓ | 1 |
| 3 | Identify number **2**. | Tile roof/Tile/Roof tile/Concrete tile/roof covering ✓ | 1 |
| 4 | Identify number **3**. | Gutter ✓ | 1 |
| 5 | Identify number **4**. | Downpipe ✓ | 1 |
| 6 | Identify number **5**. | North point/North direction/True North ✓ | 1 |
| 7 | Identify number **6** | NGL/Natural ground level/Ground level ✓ | 1 |
| 8 | Identify number **7** | Window Sill ✓ | 1 |
| 9 | Name the type of roof on the eastern side of the house. | Gable ✓ | 1 |
| 10 | Name the type of roof on the western side of the house. | Hipped roof ✓ | 1 |
| 11 | Name the material that can be used for the fascia board? | Wood/Timber/Cement fibre/uPVC/Plastic/Galvanised sheet metal ✓ | 1 |
| 12 | On how many sides of the building will you find fascia boards? | 3 sides ✓ | 1 |
| 13 | Draw the top view (roofline) of the roof for the elevation indicated in FIGURE 6.1 in the column alongside . | 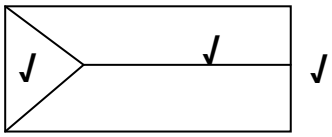  | 3 |
| | | **TOTAL** | **15** |

## QUESTION 6: GRAPHICS AND COMMUNICATION
## ANSWER SHEET 6.2

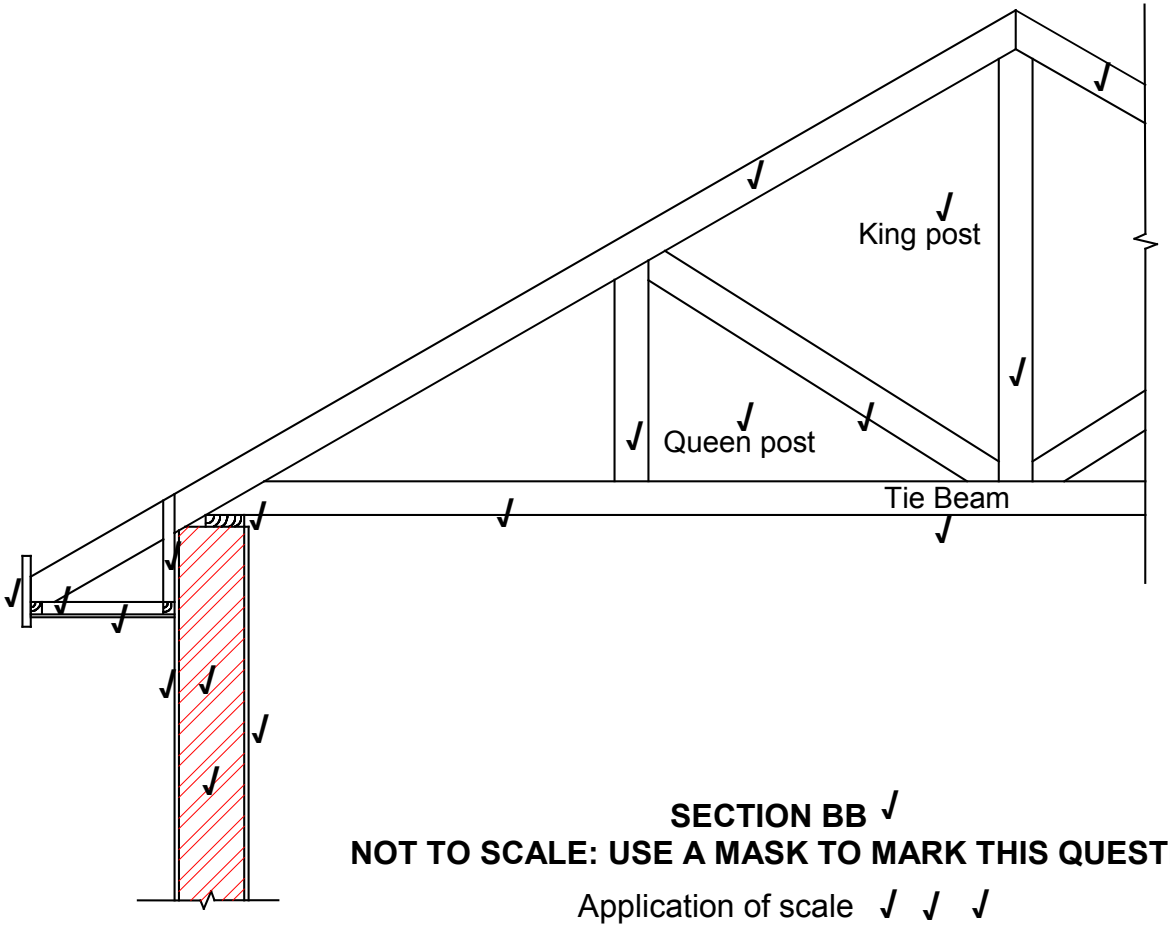


**SECTION BB √**

**NOT TO SCALE: USE A MASK TO MARK THIS QUESTION**

Application of scale √ √ √

Correctness of drawing: **Wall √ Closed eave √ Roof truss √**

- **All parts of the drawing must be correctly drawn to receive a mark.**
- **If the section is drawn the wrong way around deduct one mark**

| ASSESSMENT CRITERIA | MARKS | LM |
|---|---|---|
| Correctness of drawing | 3 | |
| External wall | 1 | |
| Symbol for wall | 1 | |
| Plaster | 2 | |
| Wall plate | 1 | |
| Tie beam | 1 | |
| Rafters | 2 | |
| Strut | 1 | |
| Queen post | 1 | |
| King post | 1 | |
| Fascia board | 1 | |
| Hanger | 1 | |
| Bearer | 1 | |
| Fibre cement ceiling board | 1 | |
| Any THREE labels | 3 | |
| Print title | 1 | |
| Application of scale<br>One or two incorrect = 3<br>Three or four incorrect = 2<br>More than five incorrect = 1<br>No measurement correct = 0 | 3 | |
| **Total** | **25** | |

**[40]**

Copyright reserved